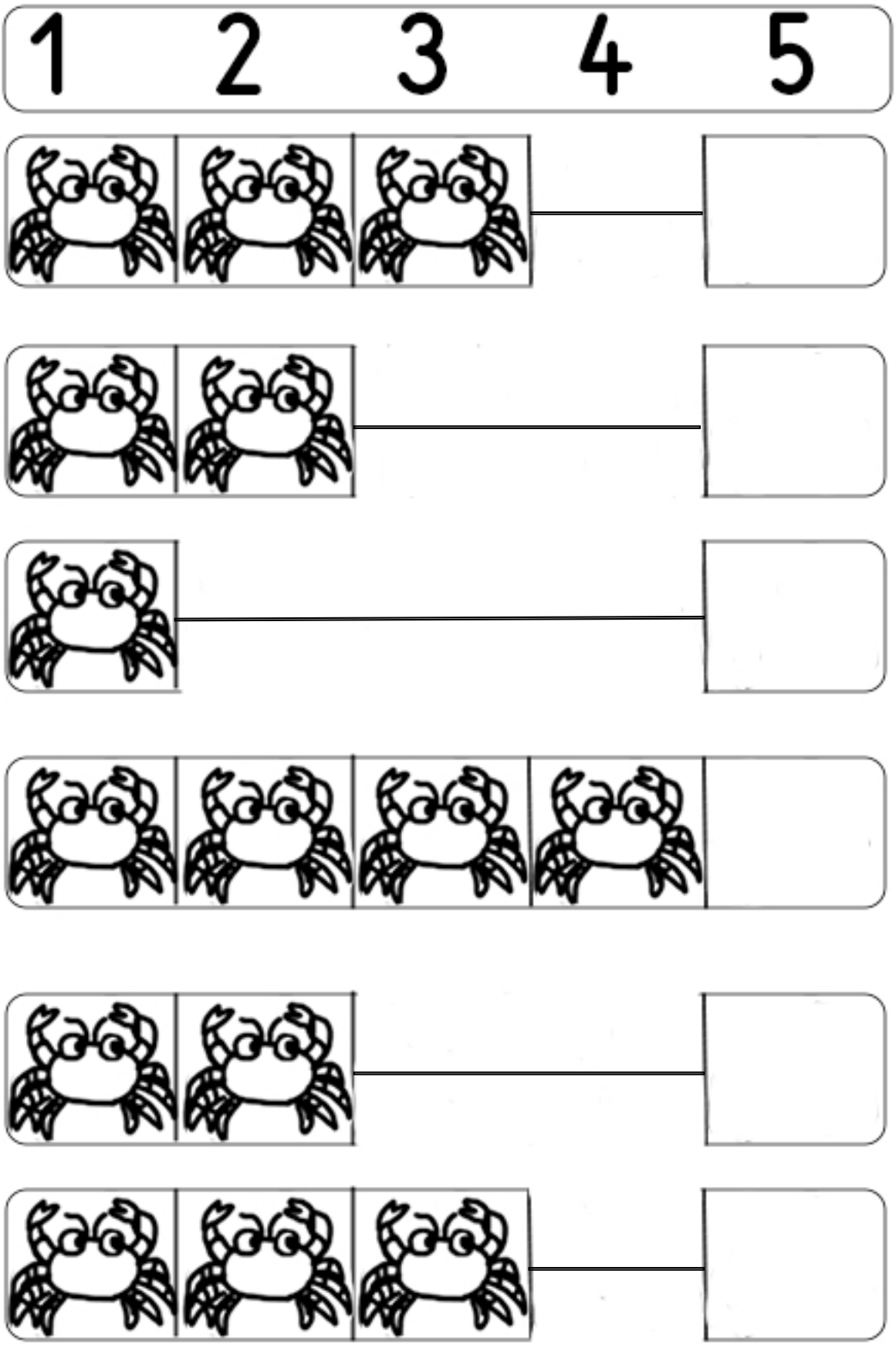

Dénombrer, reconnaître les chiffres de 1 à 4.
Combien y-a-t-il de crabes dans chaque ligne?

idée-maitresse.fr